# MESURES DE MASSES

## 1)

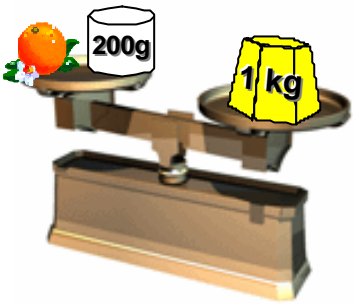

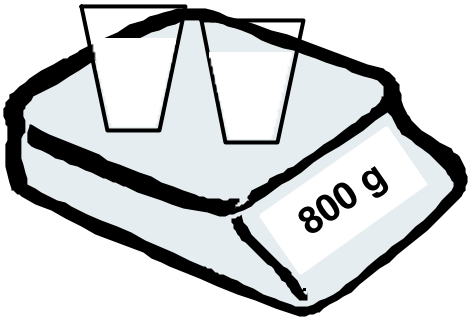

Donne le poids de chaque article.

Une orange pèse ……...

Un verre de lait pèse ……...

## 2) Compare ces différentes masses en entourant le bon signe.

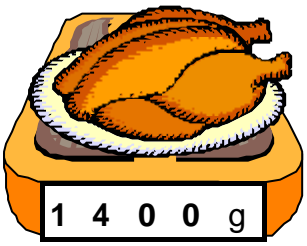


< = >

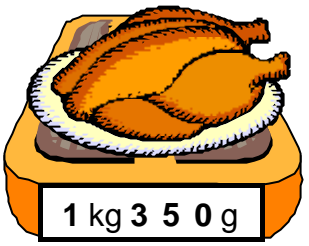


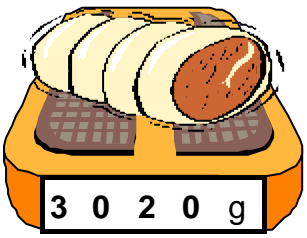


< = >

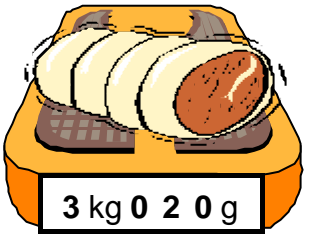


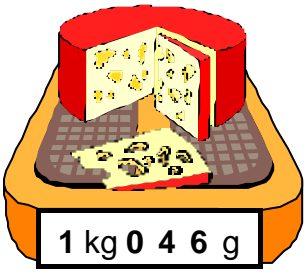


< = >

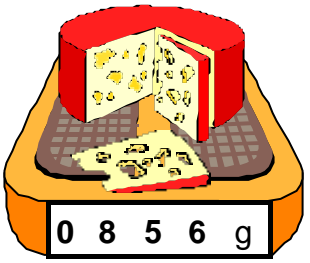

**MESURES DE MASSES**
**SOLUTION**

## 1) Donne le poids de chaque article.

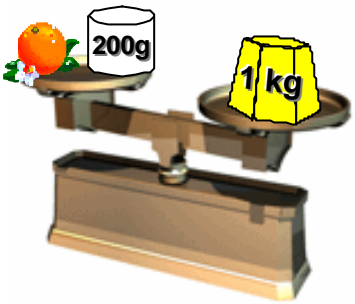


Une orange pèse 800 g.

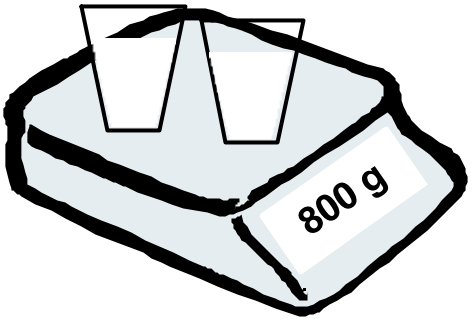


Un verre de lait pèse 400 g.

## 2) Compare ces différentes masses en entourant le bon signe.

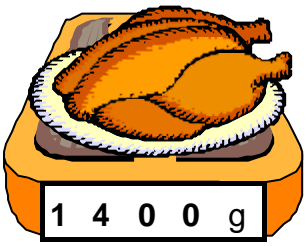


< = >

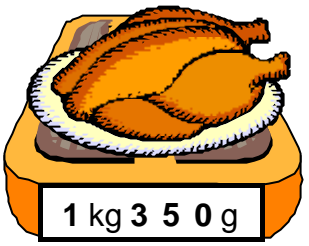


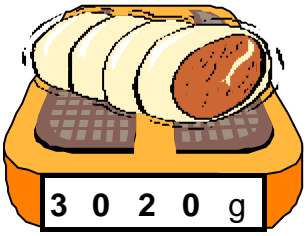


< = >

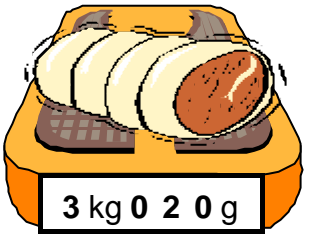


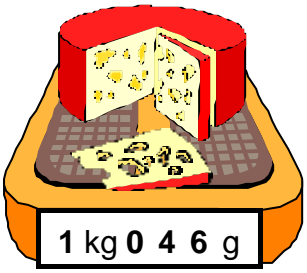


< = >

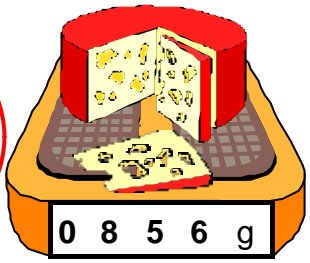